Nom : _____ Date : _____

Les additions imagées

À l'aide des fleurs, écris chaque addition puis trouve la somme.

a)

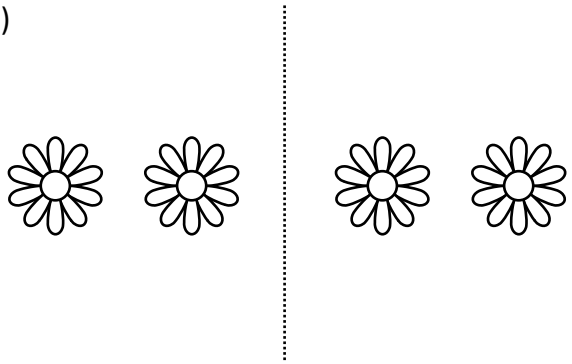

_____ + _____ = _____

b)

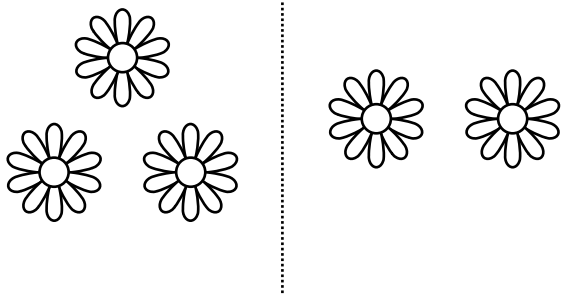

_____ + _____ = _____

c)

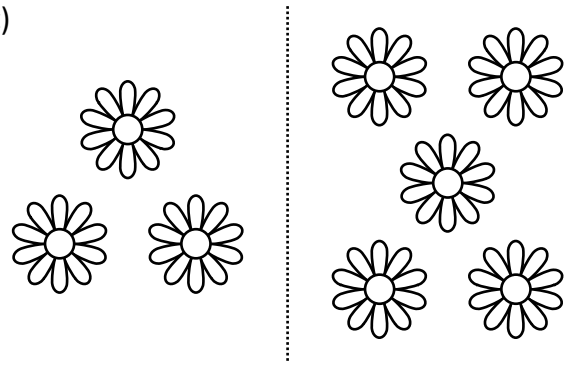

_____ + _____ = _____

d)

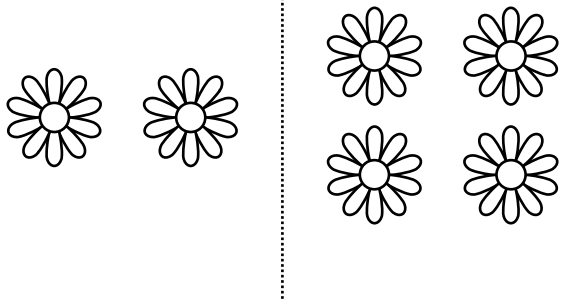

_____ + _____ = _____

e)

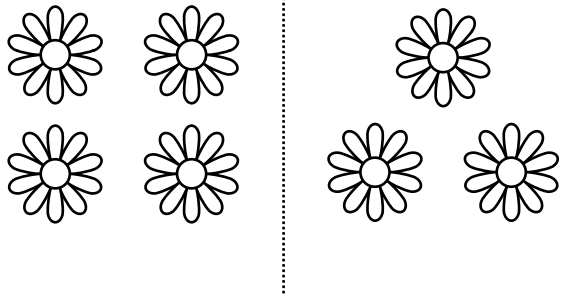

_____ + _____ = _____

f)

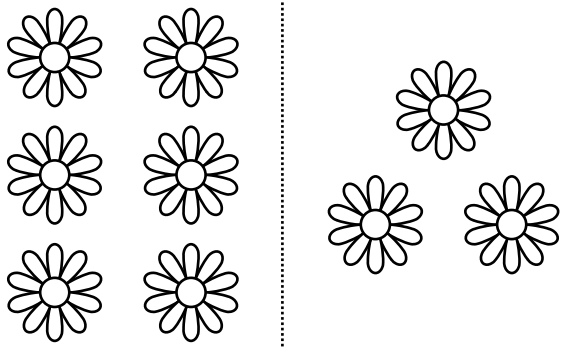

_____ + _____ = _____

Nom : _____ Date : _____

Les additions imagées

À l'aide des fleurs, écris chaque addition puis trouve la somme.

a)

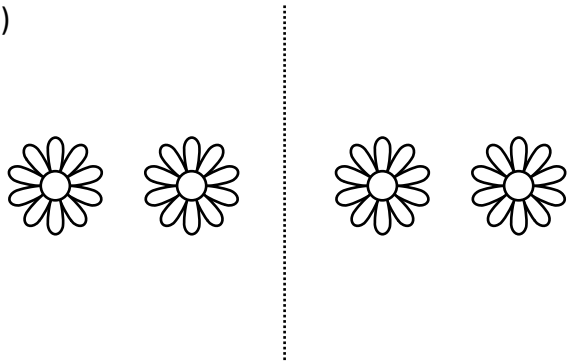

2 + 2 = 4

b)

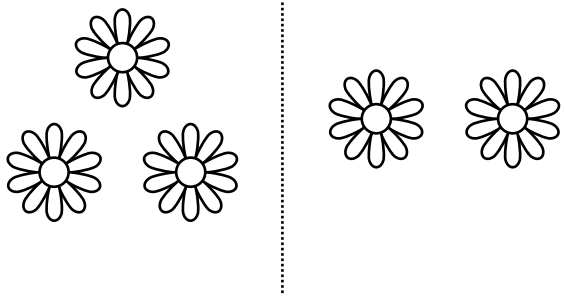

3 + 2 = 5

c)

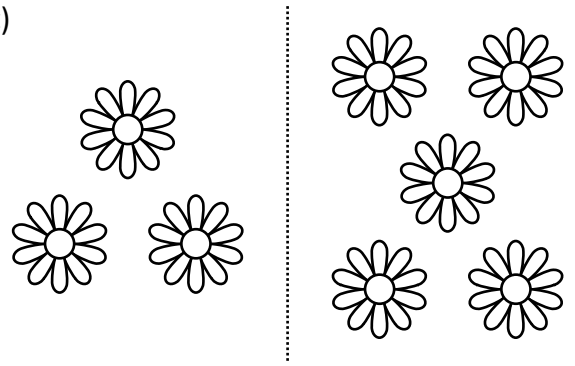

3 + 5 = 8

d)

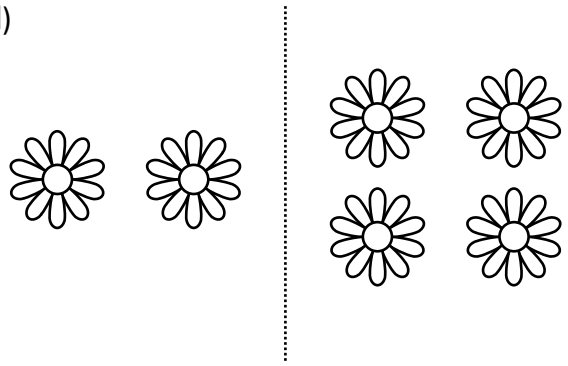

2 + 4 = 6

e)

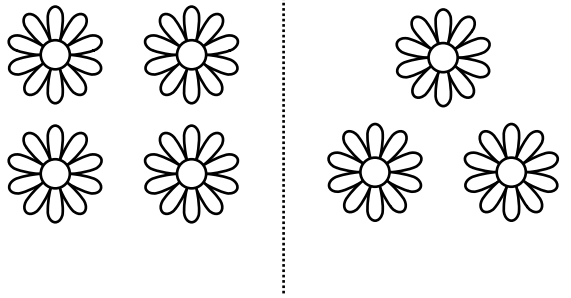

4 + 3 = 7

f)

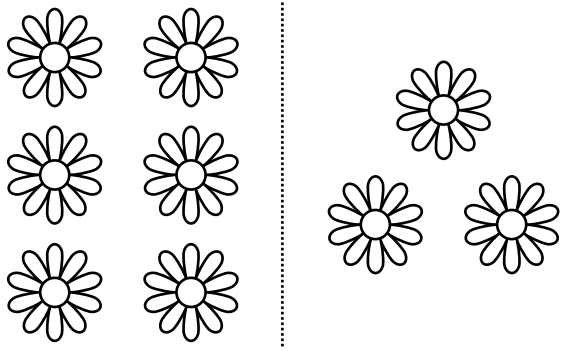

6 + 3 = 9