Nom : _____ Date : _____

Les fractions

Colorie les figures qui sont séparées en parties égales.

a) 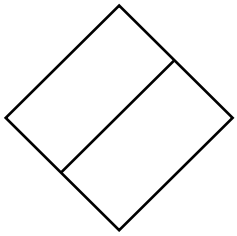	b) 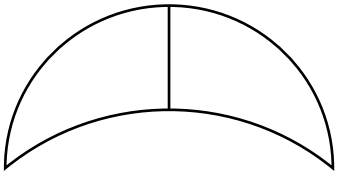	c) 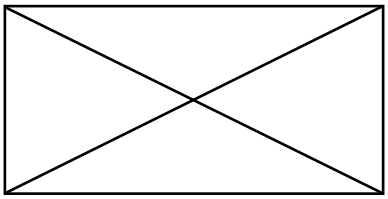
d) 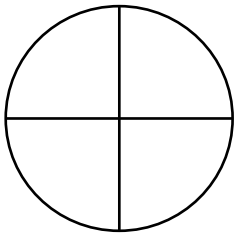	e) 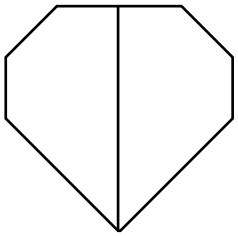	f) 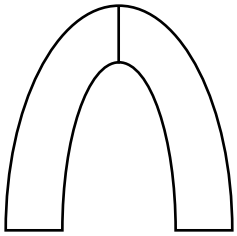
g) 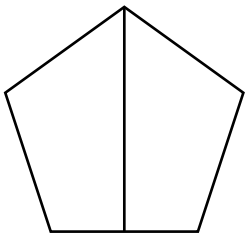	h) 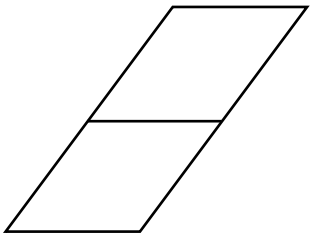	i) 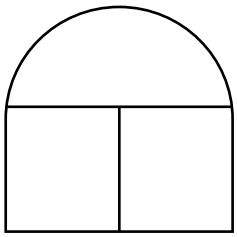
j) 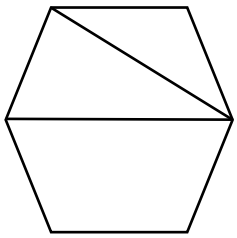	k) 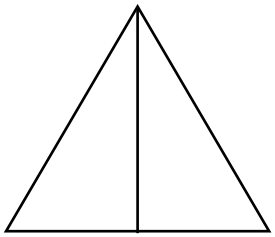	l) 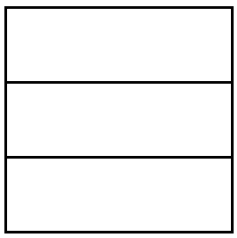

Nom : _____ Date : _____

Les fractions

Colorie les figures qui sont séparées en parties égales.

a)

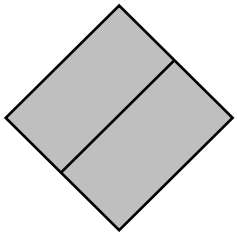

b)

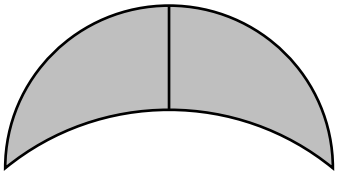

c)

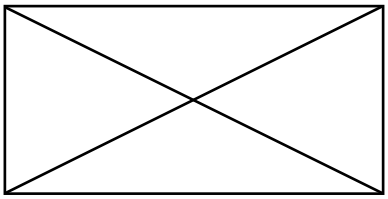

d)

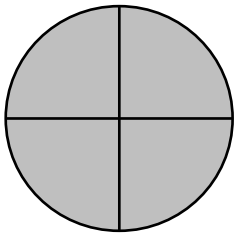

e)

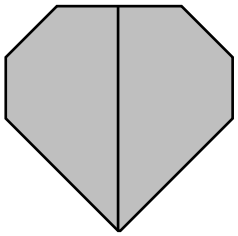

f)

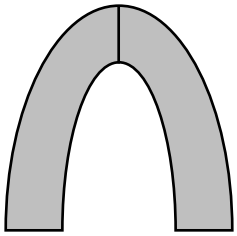

g)

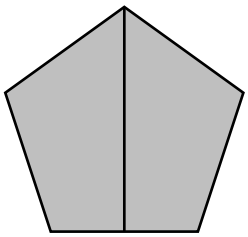

h)

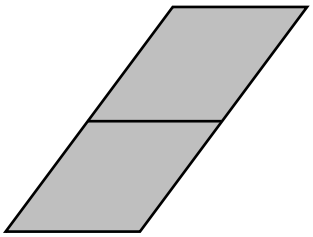

i)

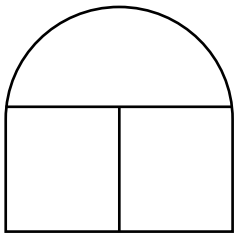

j)

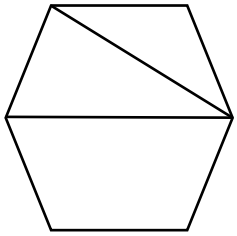

k)

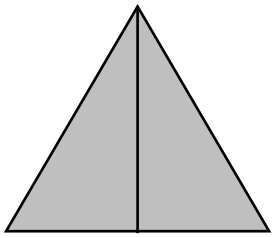

l)

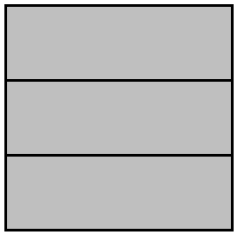