Nom : _____ Date : _____

Estimer et mesurer

Estime la longueur de chaque crayon en centimètres.

Mesure ensuite chacun des crayons à l'aide d'une règle graduée en centimètres.

	Crayons	Estimations (en cm)	Mesures (en cm)
a)	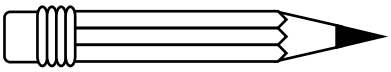		
b)	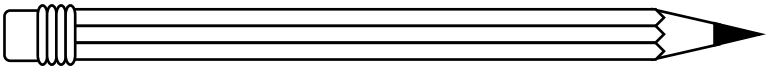		
c)	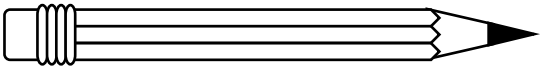		
d)	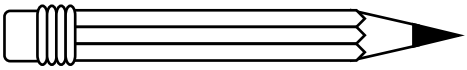		
e)	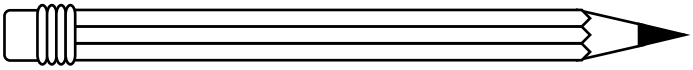		
f)	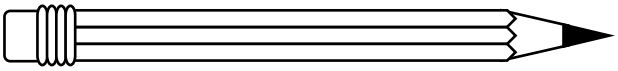		
g)	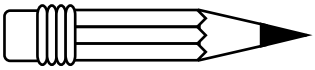		
h)	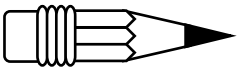		

Nom : _____ Date : _____

Estimer et mesurer

Estime la longueur de chaque crayon en centimètres.

Mesure ensuite chacun des crayons à l'aide d'une règle graduée en centimètres.

	Crayons	Estimations (en cm)	Mesures (en cm)
a)	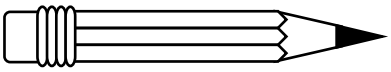	5	5
b)	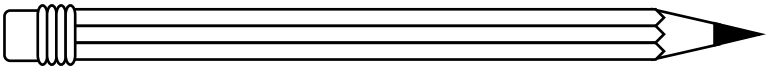	10	10
c)	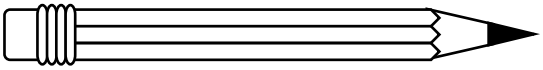	7	7
d)	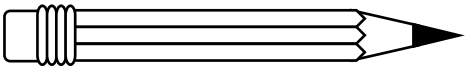	6	6
e)	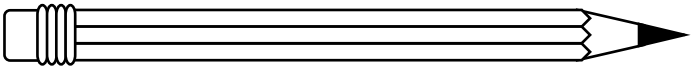	9	9
f)	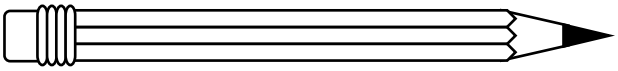	8	8
g)	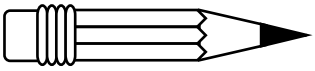	4	4
h)	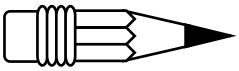	3	3