Nom : _____ Date : _____

Compter jusqu'à 40

Écris les nombres manquants.

1				
				40

CORRIGÉ

Nom : _____ Date : _____

Compter jusqu'à 40

Écris les nombres manquants.

1	2	3	4	5
6	7	8	9	10
11	12	13	14	15
16	17	18	19	20
21	22	23	24	25
26	27	28	29	30
31	32	33	34	35
36	37	38	39	40