Nom : _____ Date : _____

L’ordre croissant

Dans chaque encadré, numérote les éléments du plus petit (1) au plus grand (4).

a)

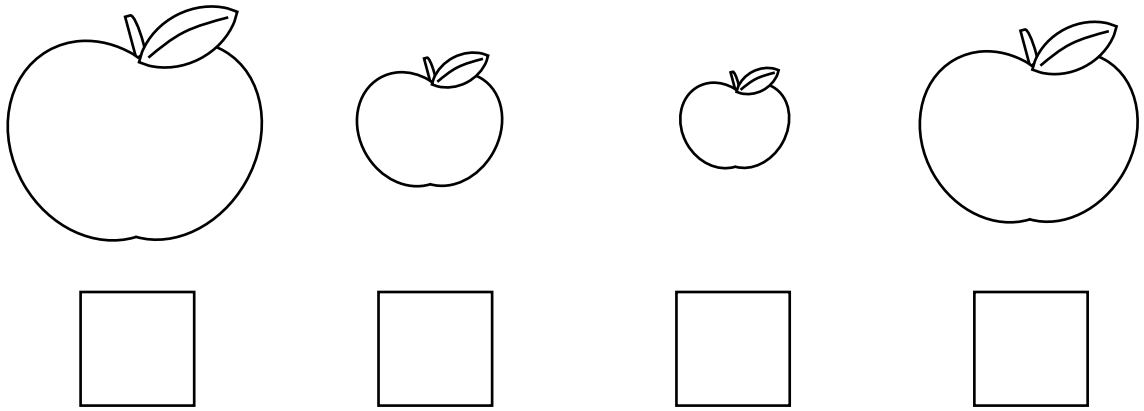

b)

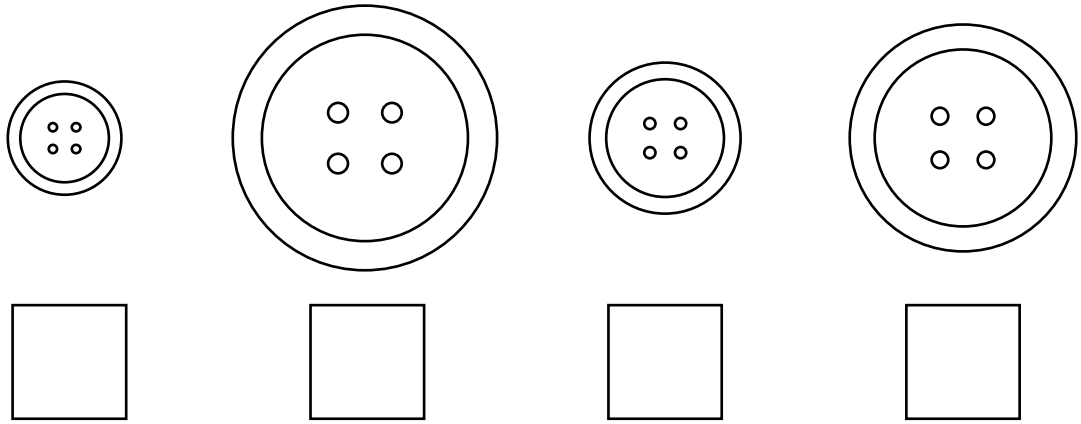

c)

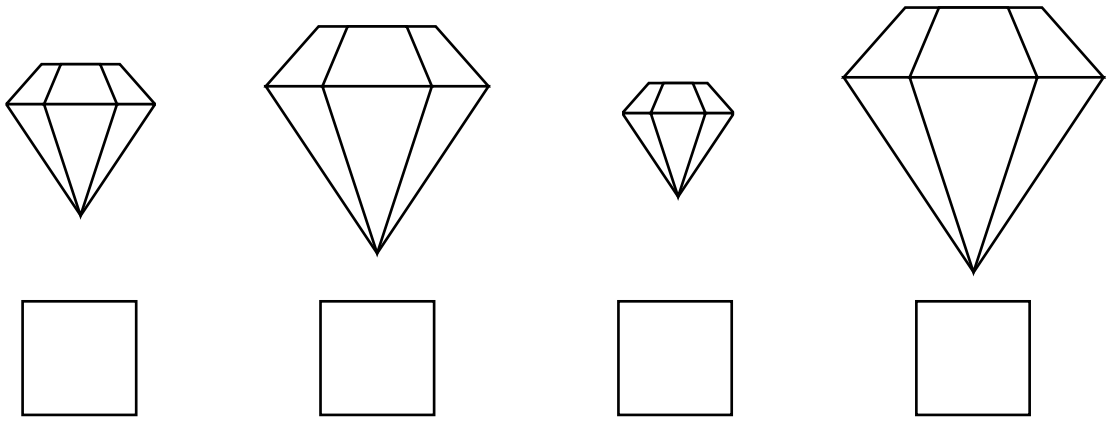

Nom : _____ Date : _____

L'ordre croissant

Dans chaque encadré, numérote les éléments du plus petit (1) au plus grand (4).

a)

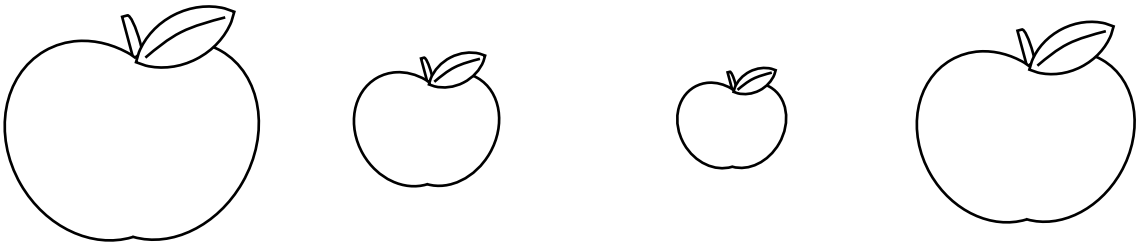

4 2 1 3

b)

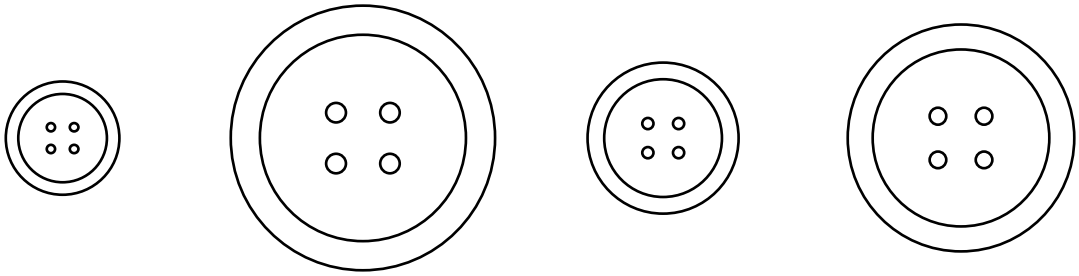

1 4 2 3

c)

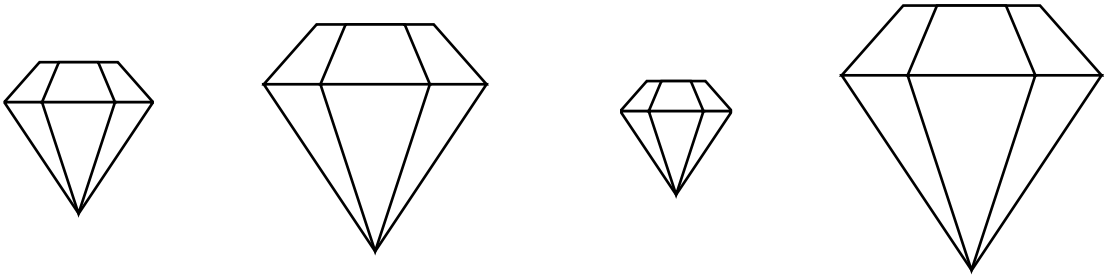

2 3 1 4