Nom : _____ Date : _____

# Les figures planes

Compte et écris le nombre de côtés que possède chaque figure plane.

| | | |
|---|---|---|
| a) 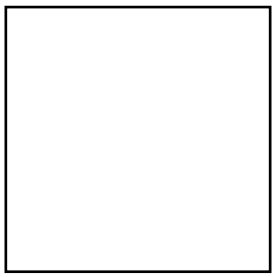 _____ côtés | b) 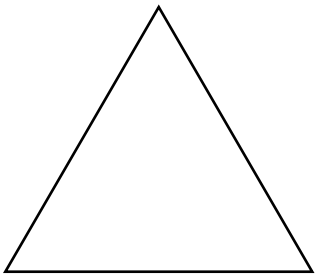 _____ côtés | c) 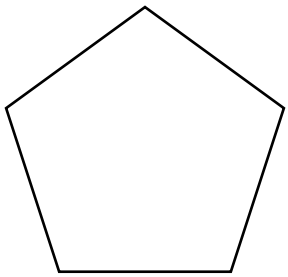 _____ côtés |
| d) 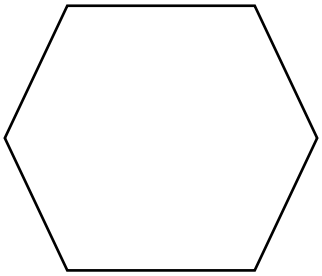 _____ côtés | e) 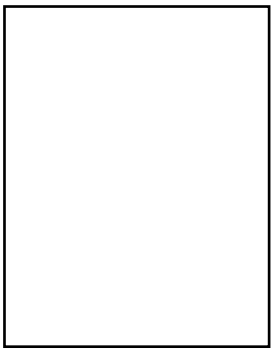 _____ côtés | f) 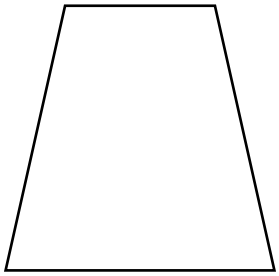 _____ côtés |
| g) 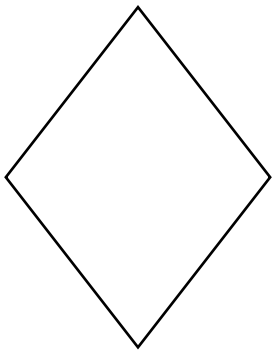 _____ côtés | h) 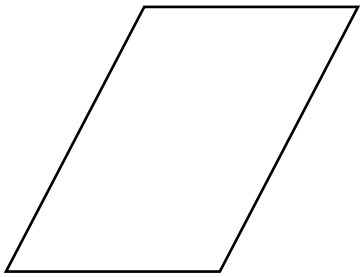 _____ côtés | i) 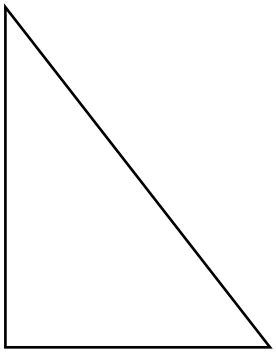 _____ côtés |