Nom : _____ Date : _____

Halloween
Compter jusqu'à 9

Encercle le nombre de friandises qui correspond à la quantité représentée dans le tableau.

a)

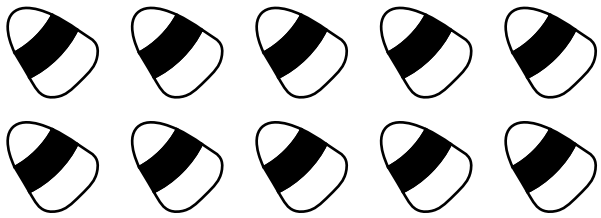

●				
●				

b)

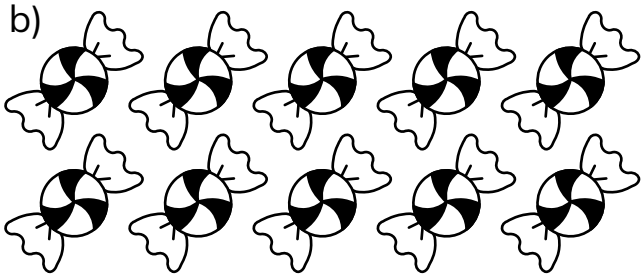

●				

c)

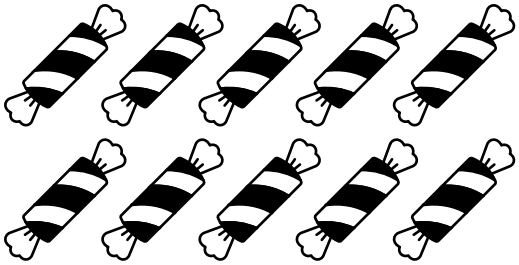

●	●	●		
●	●			

d)

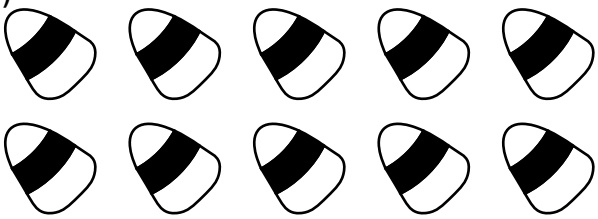

●	●	●	●	
●	●	●	●	

e)

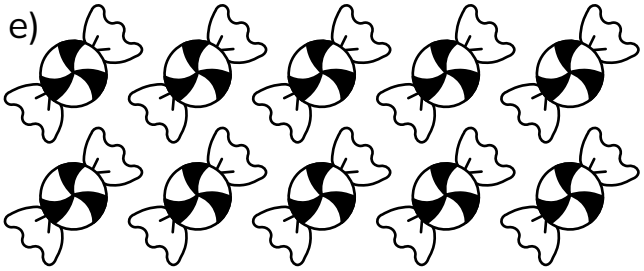

●	●	●	●	
●	●	●		

f)

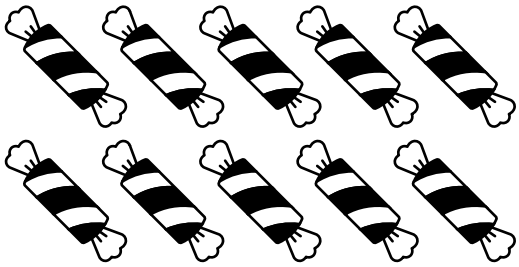

●	●	●	●	●
●	●	●	●	

© www.popmeninges.com

CORRIGÉ

Nom : _____ Date : _____

Halloween
Compter jusqu'à 9

Encercle le nombre de friandises qui correspond à la quantité représentée dans le tableau.

a)

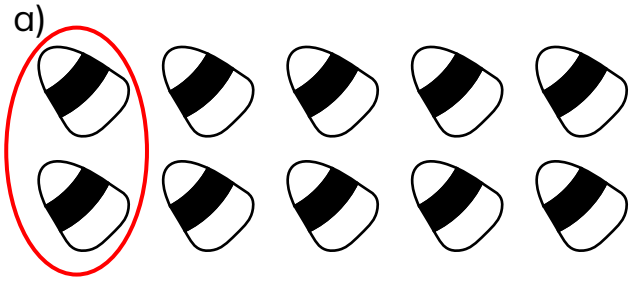

●				
●				

b)

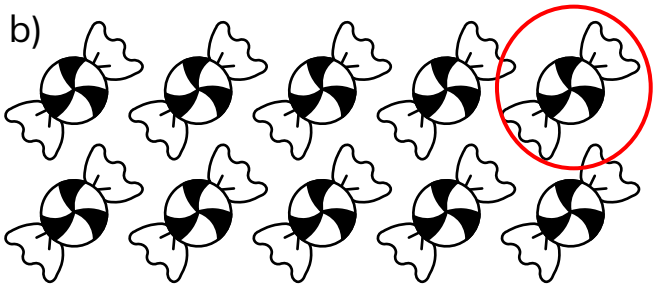

●				

c)

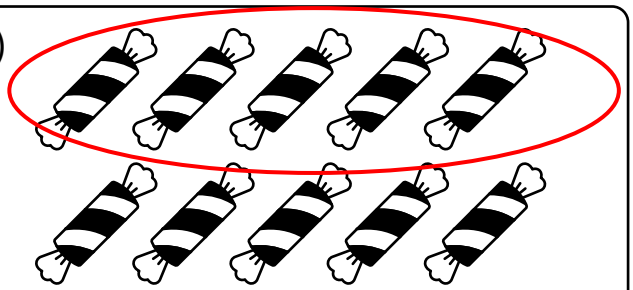

●	●	●		
●	●			

d)

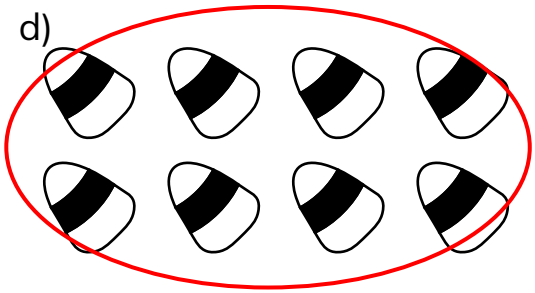

●	●	●	●	
●	●	●	●	

e)

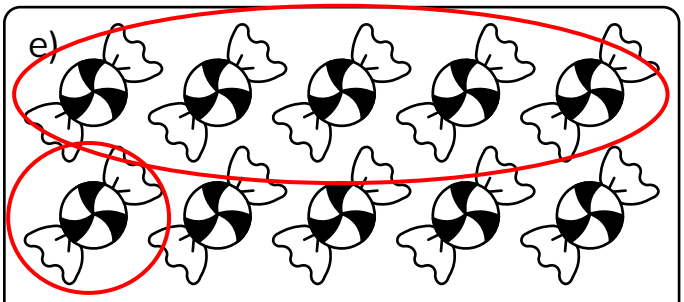

●	●	●	●	
●	●	●		

f)

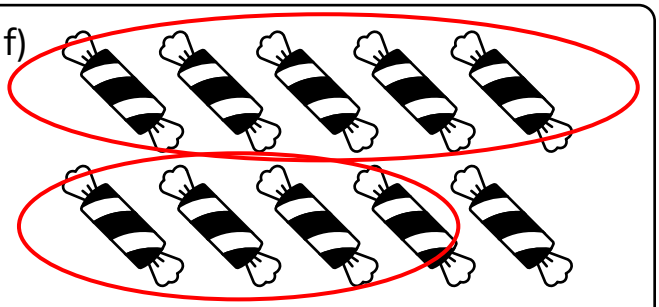

●	●	●	●	●
●	●	●	●	

© www.popmeninges.com