Nom : _____ Date : _____

Les soustractions imagées

Trouve la différence de chaque soustraction.

a)

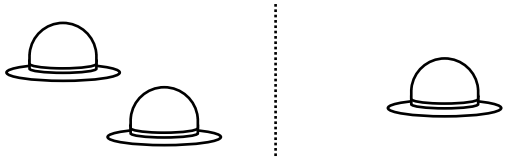

2 - 1 = _____

b)

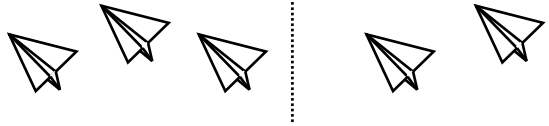

3 - 2 = _____

c)

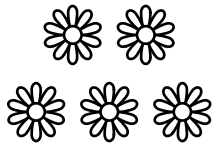

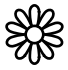

5 - 1 = _____

d)

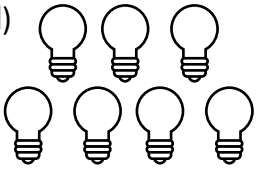

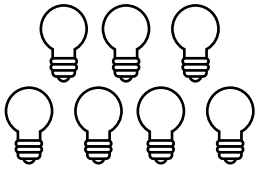

7 - 7 = _____

e)

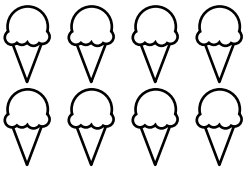

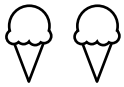

8 - 2 = _____

f)

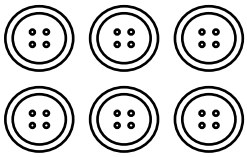

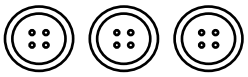

6 - 3 = _____

g)

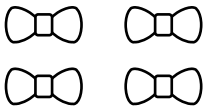

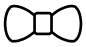

4 - 1 = _____

h)

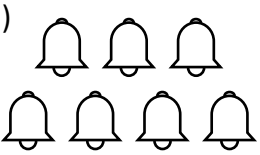

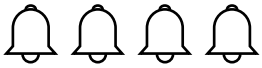

7 - 4 = _____

i)

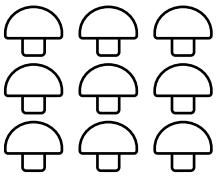

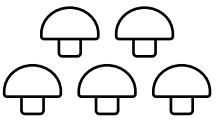

9 - 5 = _____

j)

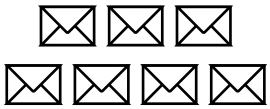

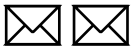

7 - 2 = _____