Nom : _____ Date : _____

# Les additions imagées

Trouve la somme de chaque addition.

a)

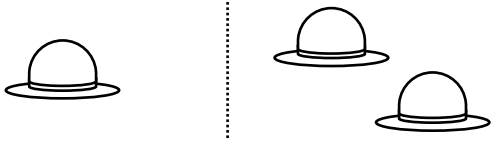

1 + 2 = _____

b)

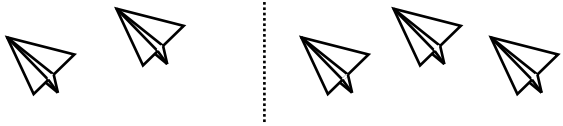

2 + 3 = _____

c)

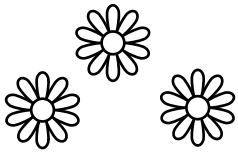

3 + 0 = _____

d)

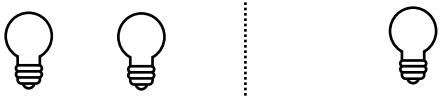

2 + 1 = _____

e)

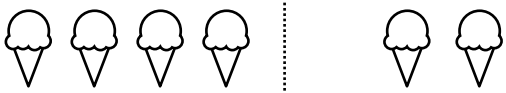

4 + 2 = _____

f)

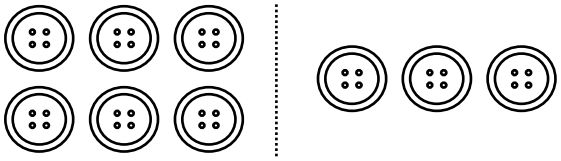

6 + 3 = _____

g)

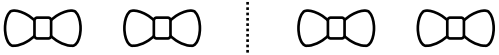

2 + 2 = _____

h)

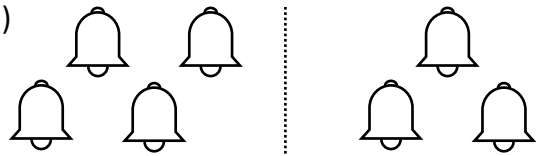

4 + 3 = _____

i)

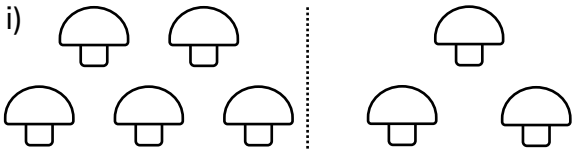

5 + 3 = _____

j)

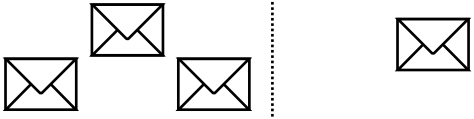

3 + 1 = _____