Nom : _____ Date : _____

Situation dans l'espace
Les coordonnées

Dessine chaque figure dans la bonne case
en suivant la légende.

	A	B	C	D	E
5					
4					
3					
2					
1					

= (C,5)	= (B,3)	= (D,4)	= (E,3)
= (D,2)	= (A,1)	= (B,1)	= (C,1)
= (E,4)	= (C,2)	= (A,3)	= (B,4)

© www.popmeninges.com

Nom : _____ Date : _____

Situation dans l'espace
Les coordonnées

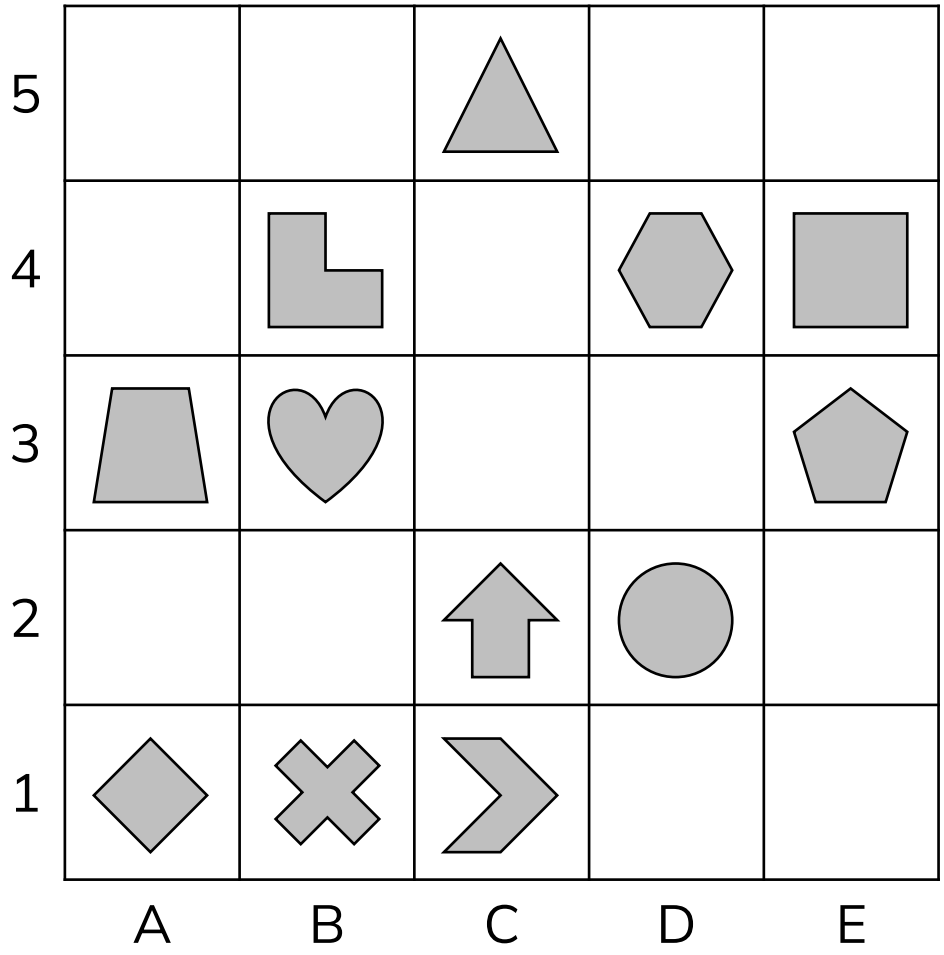

Dessine chaque figure dans la bonne case

en suivant la légende.

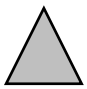 = (C,5)

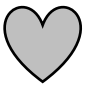 = (B,3)

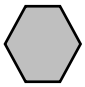 = (D,4)

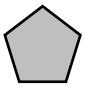 = (E,3)

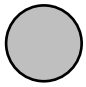 = (D,2)

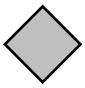 = (A,1)

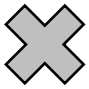 = (B,1)

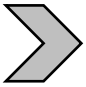 = (C,1)

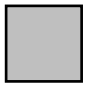 = (E,4)

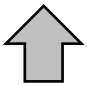 = (C,2)

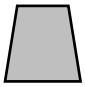 = (A,3)

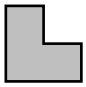 = (B,4)

© www.popmeninges.com