Nom : _____ Date : _____

Les fractions et les tiers

Colorie en bleu le tiers (1/3) de chaque figure.

a)

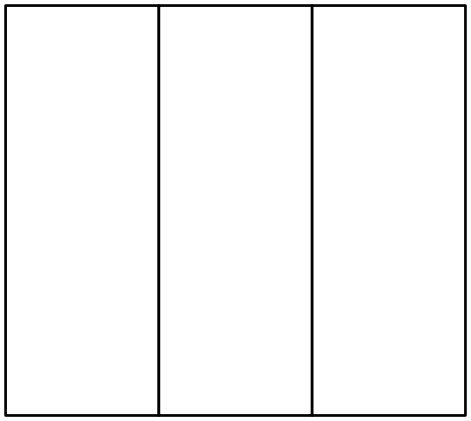

b)

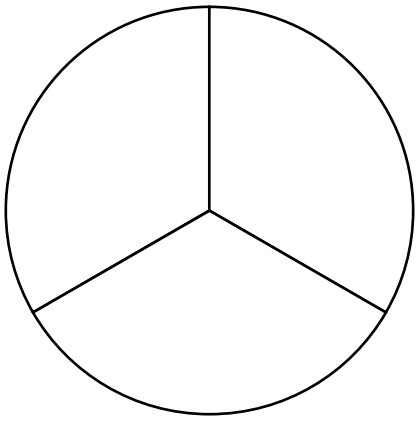

c)

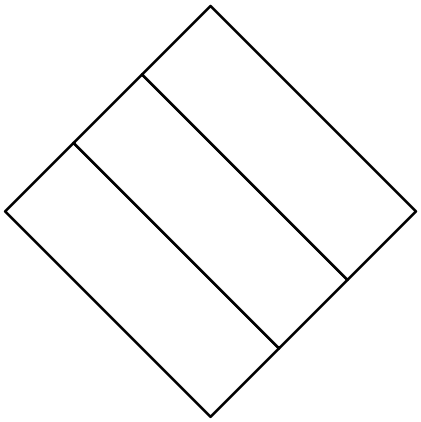

d)

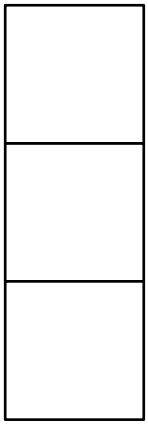

e)

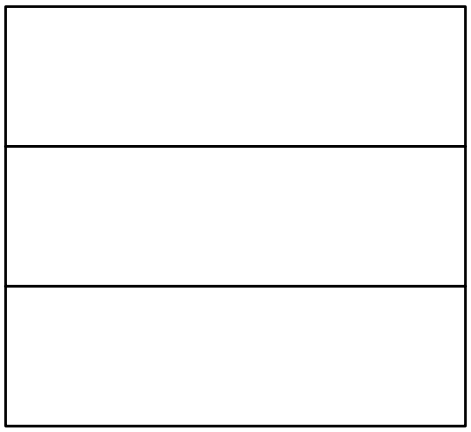

f)

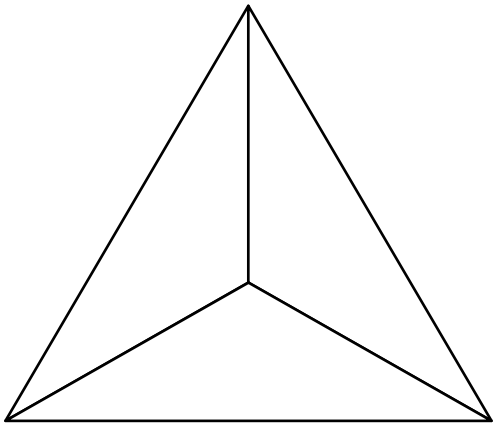

© www.popmeninges.com