Nom : _____ Date : _____

Les fractions
Éléments d'un ensemble

Colorie le nombre d'éléments qui correspond à la fraction indiquée.

Écris ensuite le nombre d'éléments que tu as coloriés dans chaque case.

a)

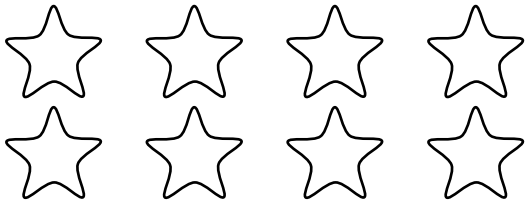

$\frac{1}{4}$ de 8 = ☐

b)

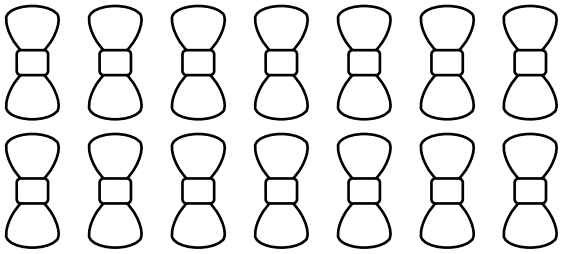

$\frac{1}{2}$ de 14 = ☐

c)

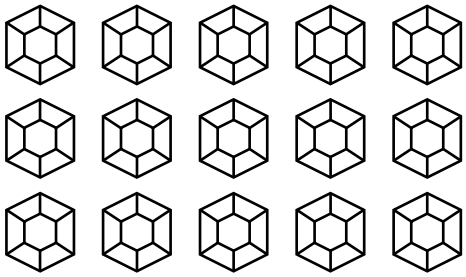

$\frac{1}{3}$ de 15 = ☐

d)

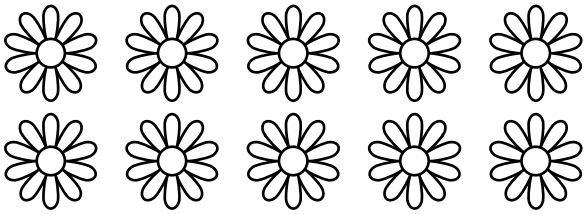

$\frac{1}{2}$ de 10 = ☐

e)

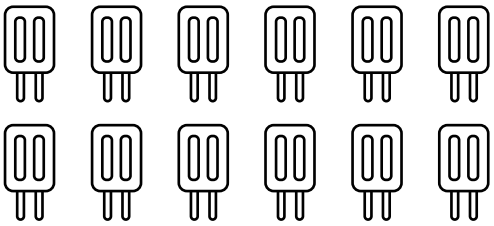

$\frac{1}{4}$ de 12 = ☐

f)

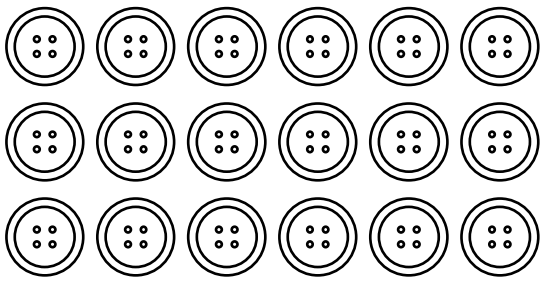

$\frac{1}{3}$ de 18 = ☐

© www.popmeninges.com