Nom : _____ Date : _____

Les dizaines et les unités

Dans chaque ensemble, trouve le nombre de dizaines et d'unités.

a)

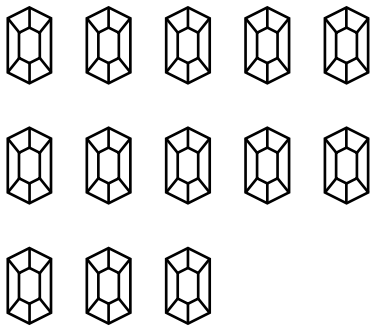

_____ dizaines + _____ unités

b)

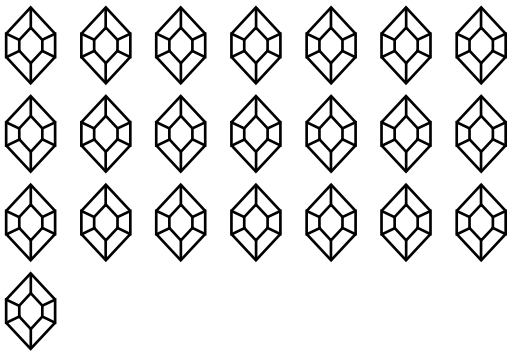

_____ dizaines + _____ unités

c)

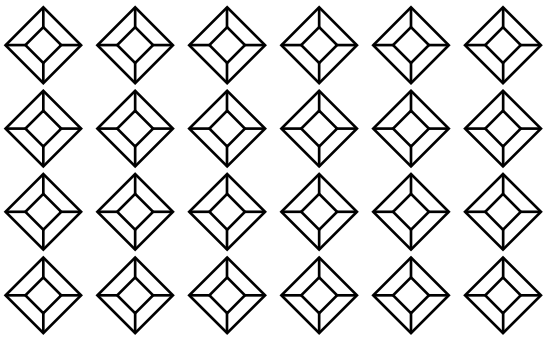

_____ dizaines + _____ unités

d)

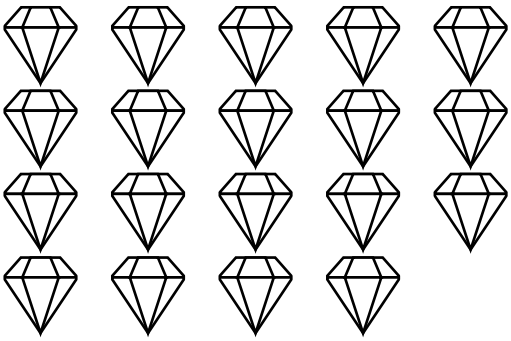

_____ dizaines + _____ unités

e)

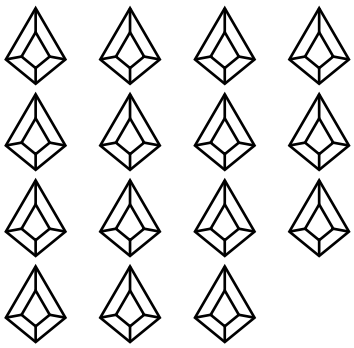

_____ dizaines + _____ unités

f)

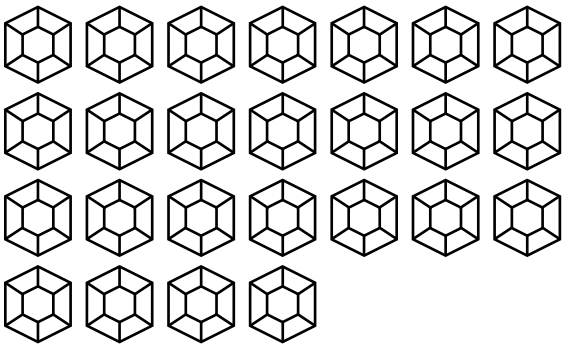

_____ dizaines + _____ unités