Nom : _____ Date : _____

Halloween
Trouver les coordonnées

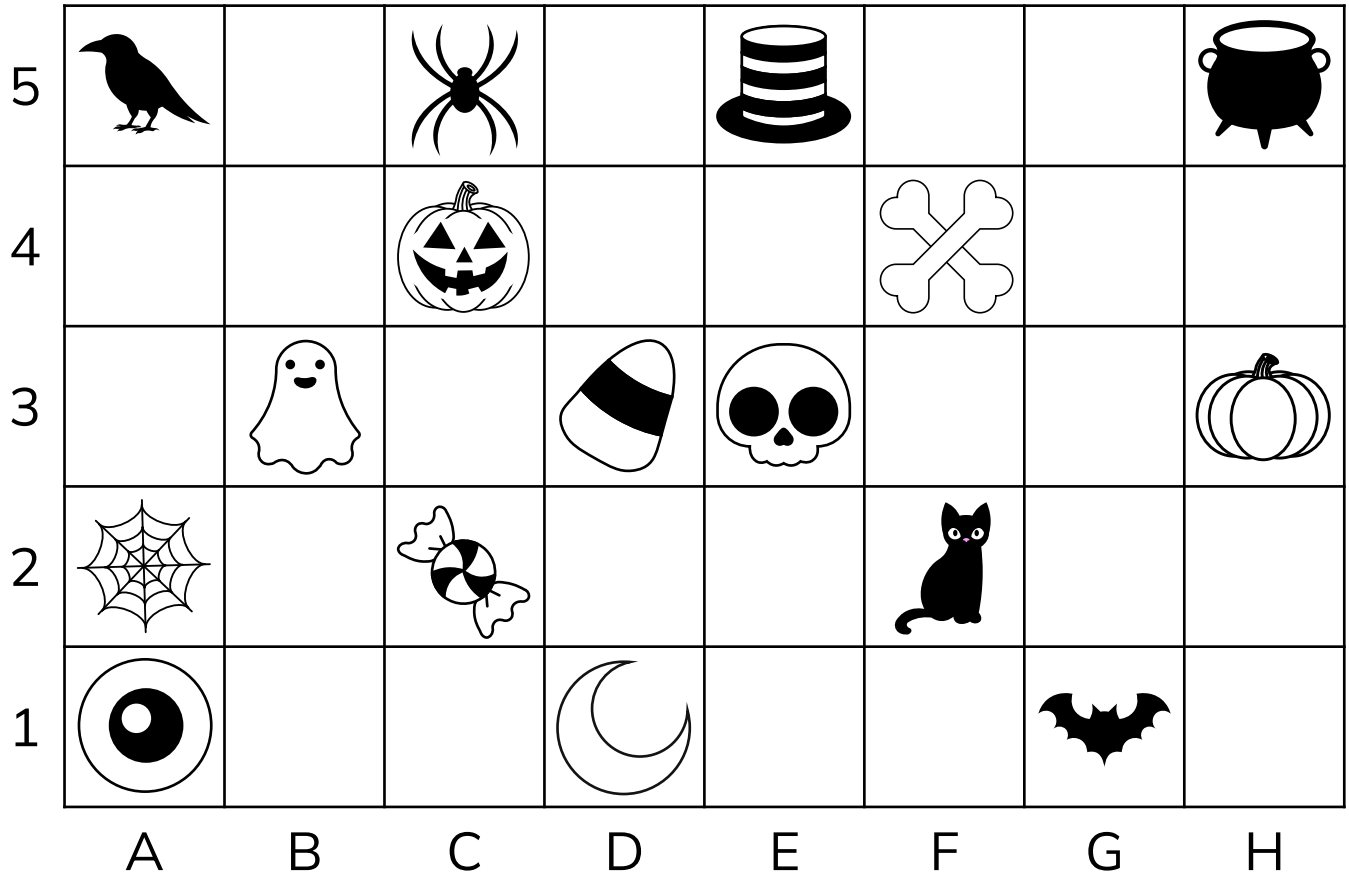

Observe bien les éléments dans la grille,

puis écris leurs coordonnées dans l'encadré.

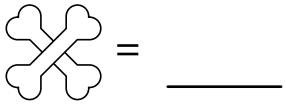 = _____

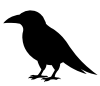 = _____

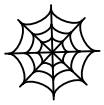 = _____

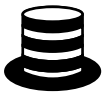 = _____

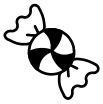 = _____

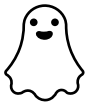 = _____

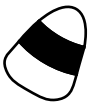 = _____

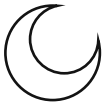 = _____

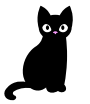 = _____

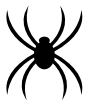 = _____

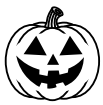 = _____

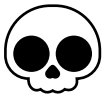 = _____

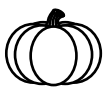 = _____

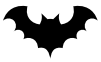 = _____

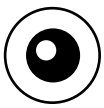 = _____

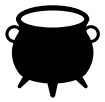 = _____

© www.popmeninges.com

CORRIGÉ

Nom : _____ Date : _____

Halloween
Trouver les coordonnées

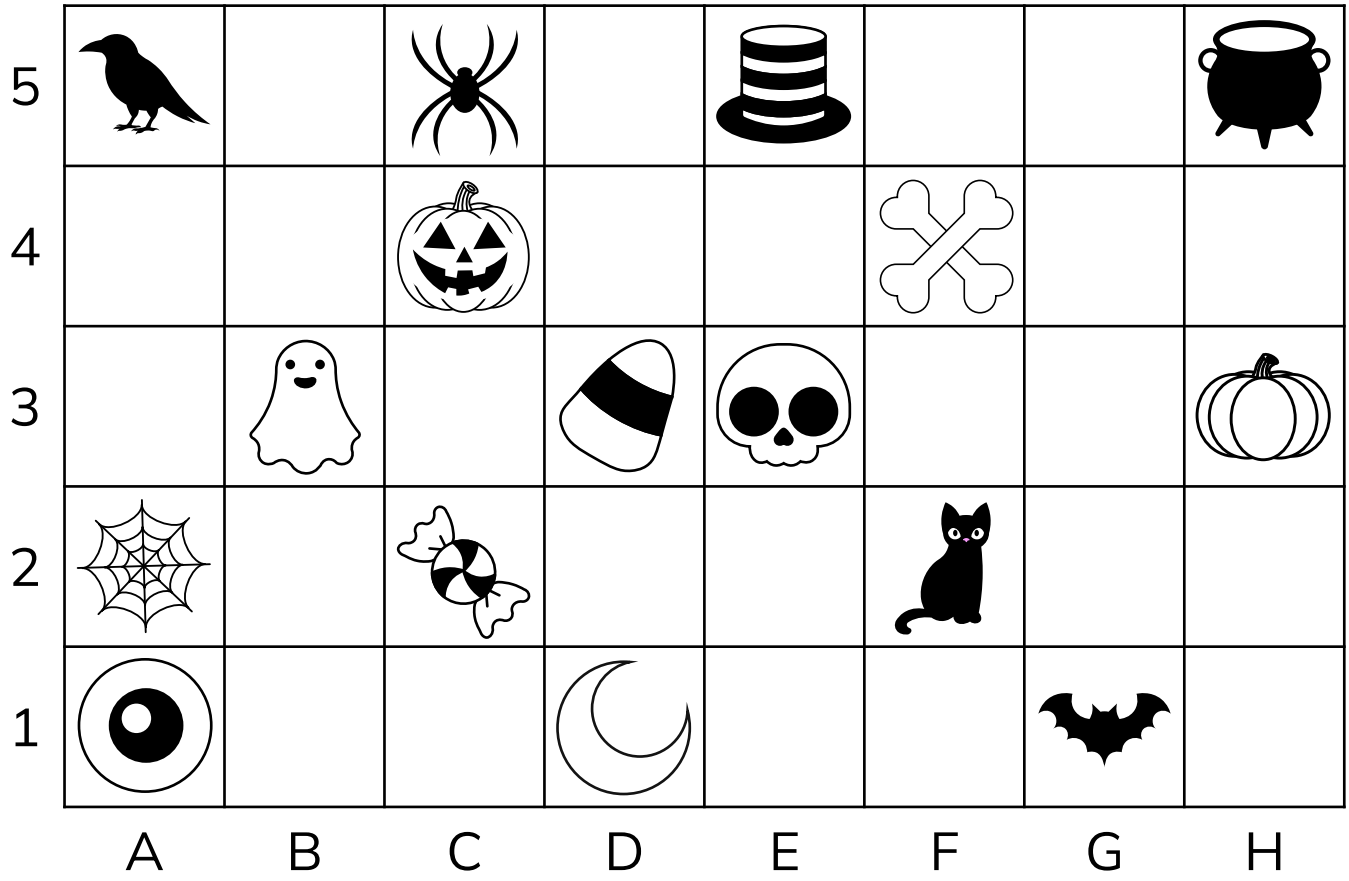

Observe bien les éléments dans la grille,

puis écris leurs coordonnées dans l'encadré.

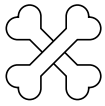 = (F,4)

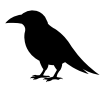 = (A,5)

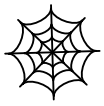 = (A,2)

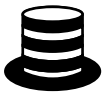 = (E,5)

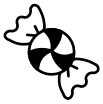 = (C,2)

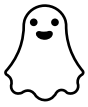 = (B,3)

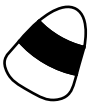 = (D,3)

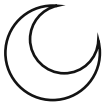 = (D,1)

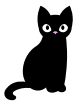 = (F,2)

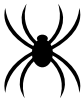 = (C,5)

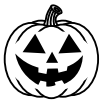 = (C,4)

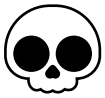 = (E,3)

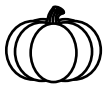 = (H,3)

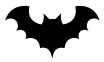 = (G,1)

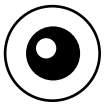 = (A,1)

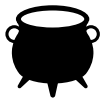 = (H,5)

© www.popmeninges.com