Nom : _____ Date : _____

Soustraire sur une droite numérique

Trouve la différence de chaque soustraction en te servant de la droite numérique.

a)

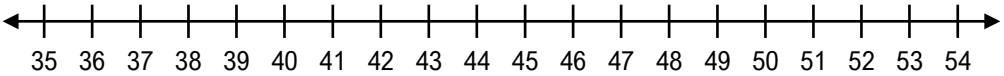

48 - 6 = ☐

b)

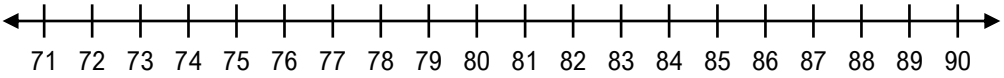

86 - 9 = ☐

c)

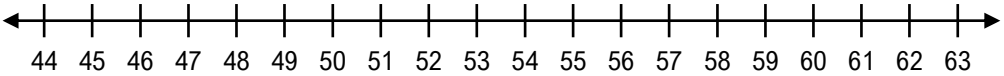

59 - 7 = ☐

d)

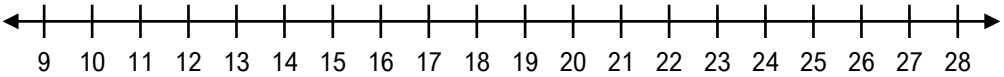

17 - 8 = ☐

e)

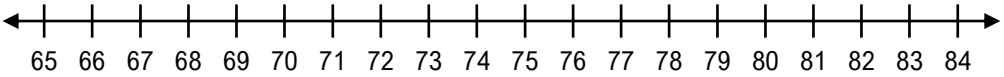

72 - 5 = ☐

f)

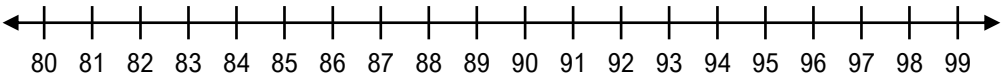

93 - 6 = ☐

Nom : _____ Date : _____

Soustraire sur une droite numérique

Trouve la différence de chaque soustraction en te servant de la droite numérique.

a)

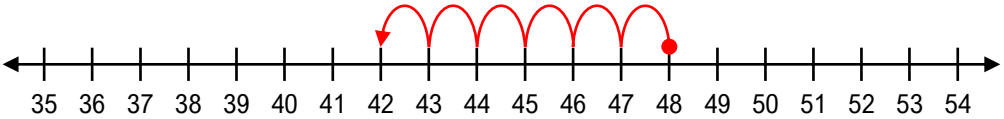

48 - 6 = 42

b)

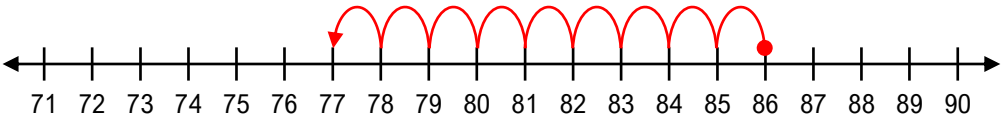

86 - 9 = 77

c)

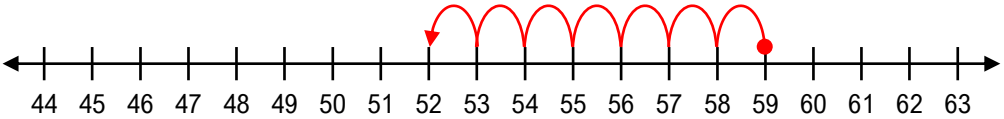

59 - 7 = 52

d)

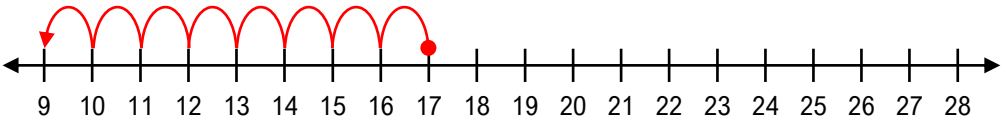

17 - 8 = 9

e)

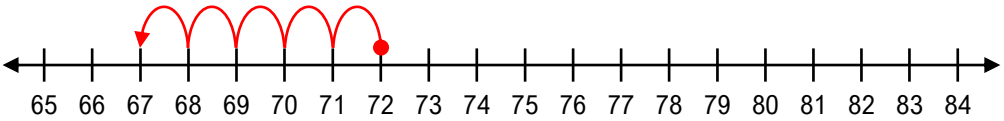

72 - 5 = 67

f)

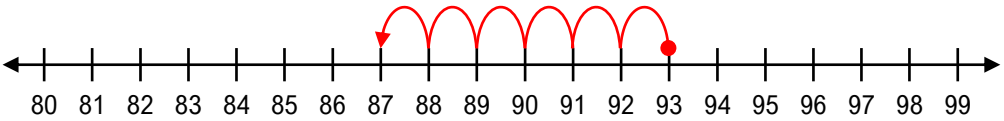

93 - 6 = 87