Nom : _____ Date : _____

Halloween
Les additions imagées

À l'aide des illustrations, trouve la somme de chaque addition.

a)	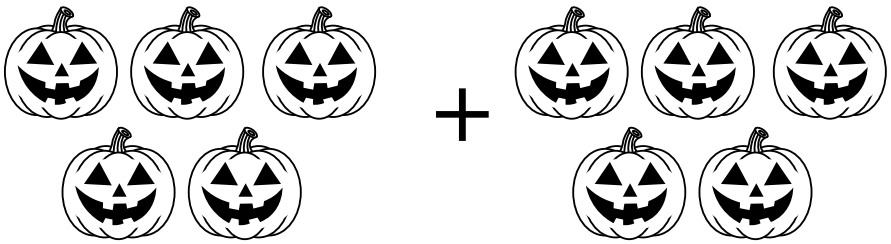	
b)	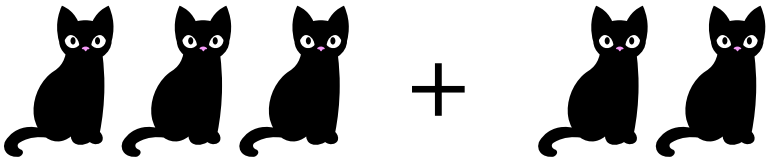	
c)	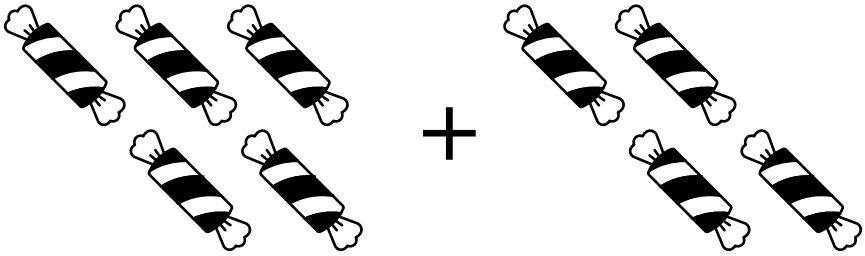	
d)	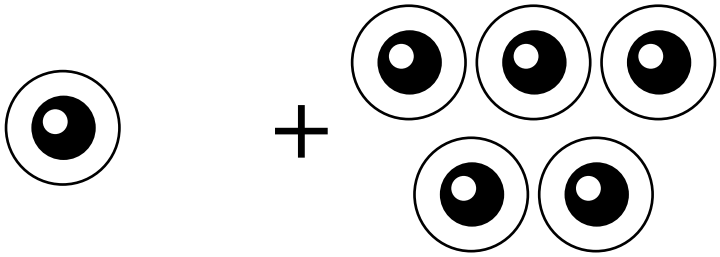	
e)	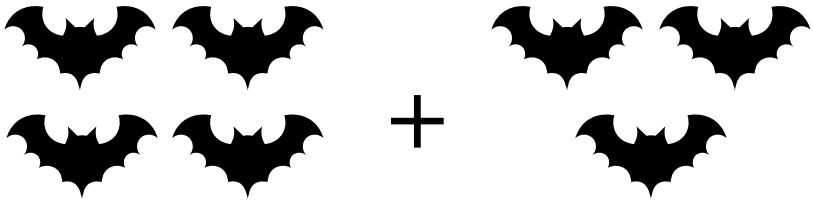	

© www.popmeninges.com

CORRIGÉ

Nom : _____ Date : _____

Halloween
Les additions imagées

À l'aide des illustrations, trouve la somme de chaque addition.

a)	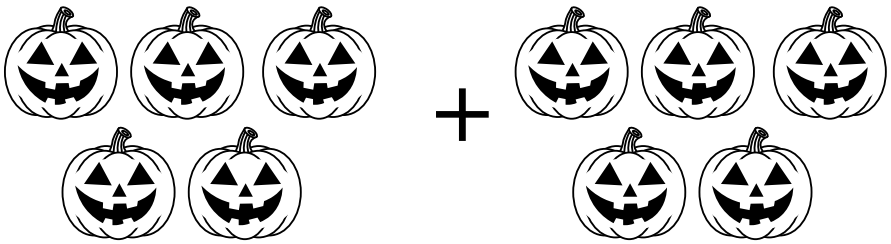	3
b)	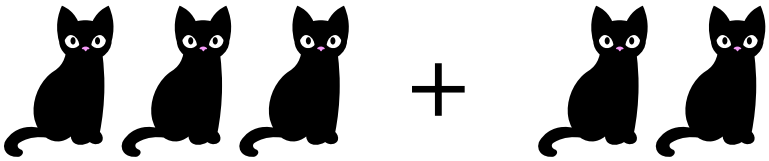	5
c)	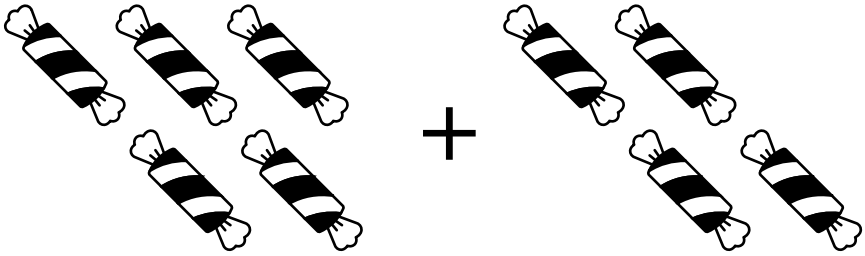	9
d)	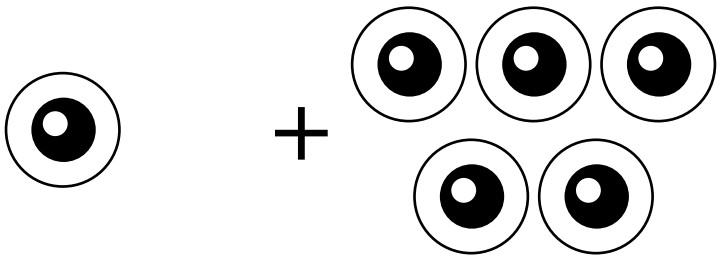	6
e)	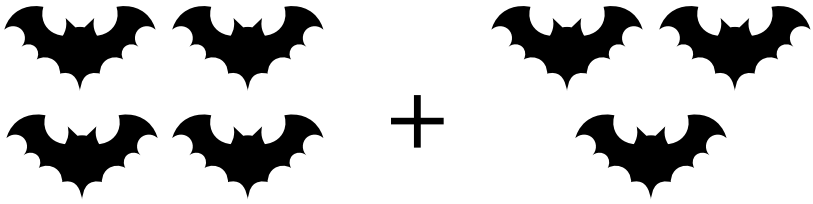	7

© www.popmeninges.com