Nom : _____ Date : _____

Les additions imagées

À l'aide des fleurs, écris chaque addition puis trouve la somme.

a)

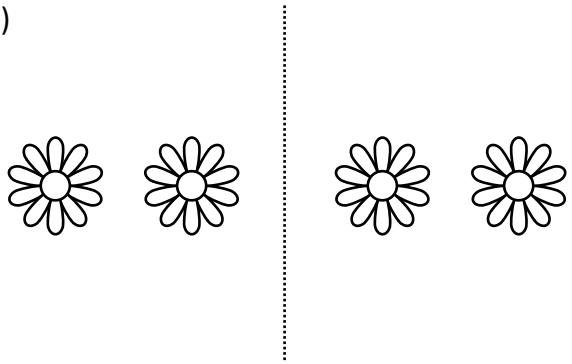

_____ + _____ = _____

b)

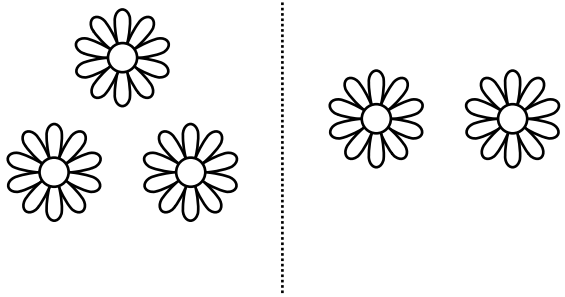

_____ + _____ = _____

c)

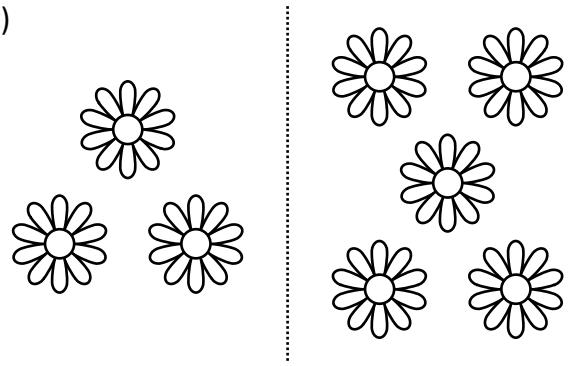

_____ + _____ = _____

d)

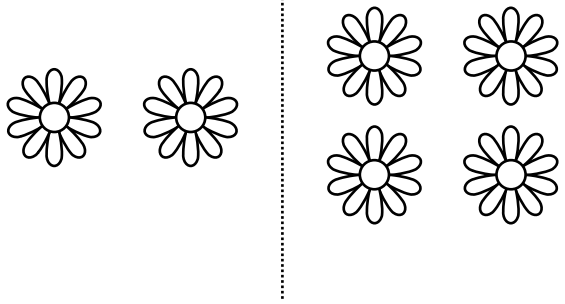

_____ + _____ = _____

e)

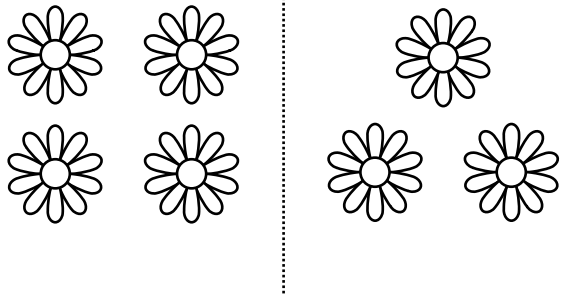

_____ + _____ = _____

f)

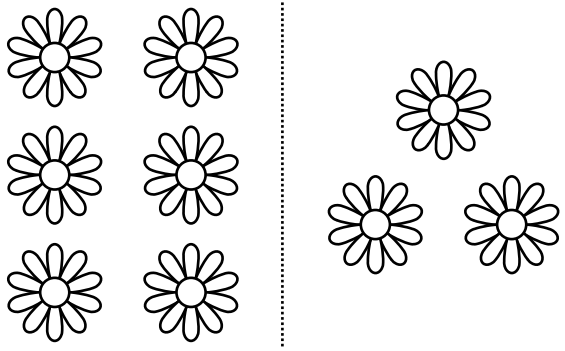

_____ + _____ = _____